Comparing decimals

Name _____ **Class** _____ **Date** _____

Which is bigger?

1.

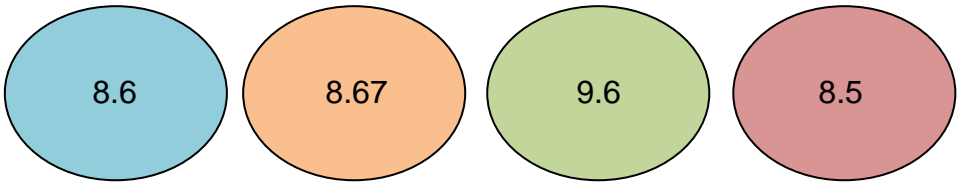

Compare the decimals and complete the sentences.

a) 8.6 is _____ than 8.5.

b) 8.6 is _____ than 8.67.

c) Write two more true statements about the set of decimals.

---

2. Complete the sentence with the correct symbol < (less than) or > (greater than).

a) 3.45 is _____ 3.4.

b) 3.25 is _____ 3.8.

3.

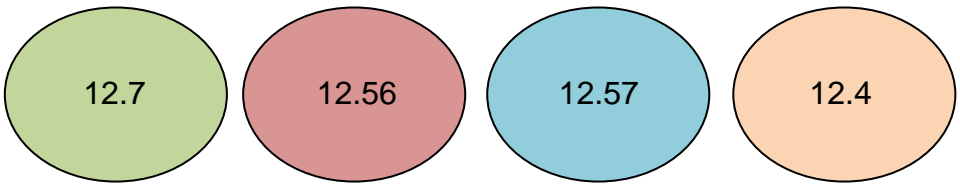

Arrange the following numbers in order from smallest to largest using the less than < symbol.

---

4. Complete the following statements about the number 12.4 using the < and > symbols.

a) 12.4 is _____ 12.48.

b) 12.4 is _____ 12.56.

c) 12.4 is _____ 12.37.

d) 12.4 is _____ 12.74.

e) 12.4 is _____ 12.28.

© Education Services Australia Ltd, 2010, except where indicated otherwise
Fraction action by Terry Jacka, St Hilda's School, Qld

5.

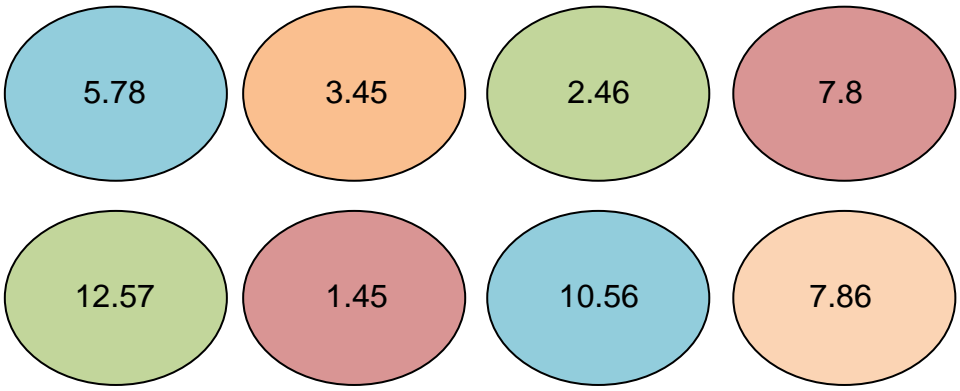

Use the following set of decimals to write as many statements as you can using the greater than > symbol.

© Education Services Australia Ltd, 2010, except where indicated otherwise